NAME _____ DATE _____

MAKE A TEN TO ADD WITH IN 20

Solve the problem by using number bond and draw a picture counting.

1) Draw to explain how to add 7 and 6 by making 10.

By using number bonds:

7 + 6

3 3

= 10 + __ = ___

By drawing pictures:

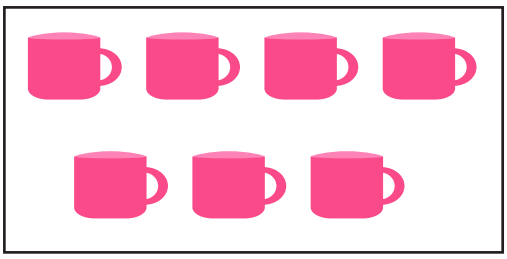

+

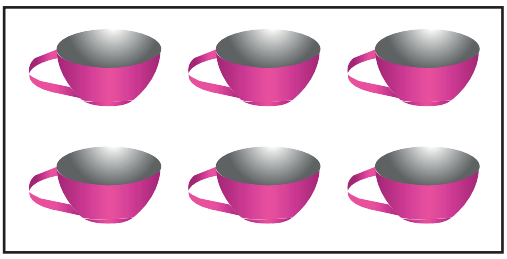

=

=

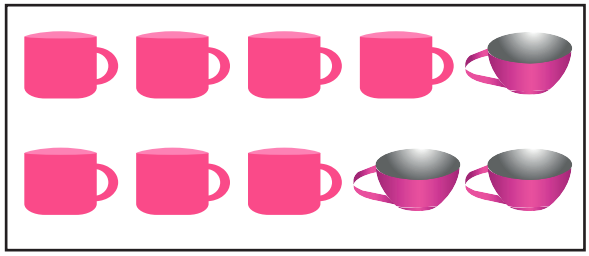

+

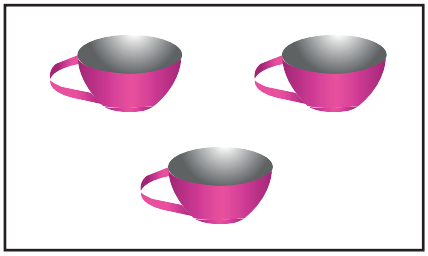

= ____ Cups

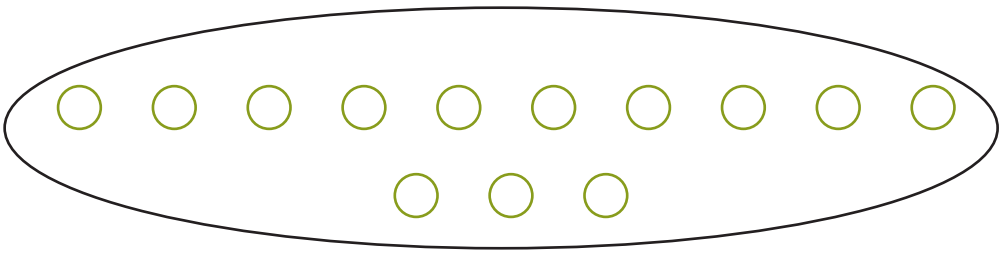

10 + 3

7 + 6

_____

edubuzzkids.com © 2015. All Rights Reserved.